Name: _____ Primary 5-a-day Bronze

22nd February

7×5

$210 - 25$

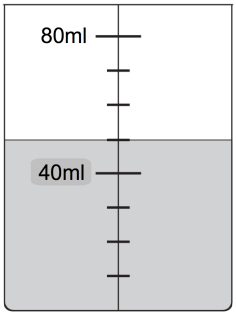

How much water is in the beaker?

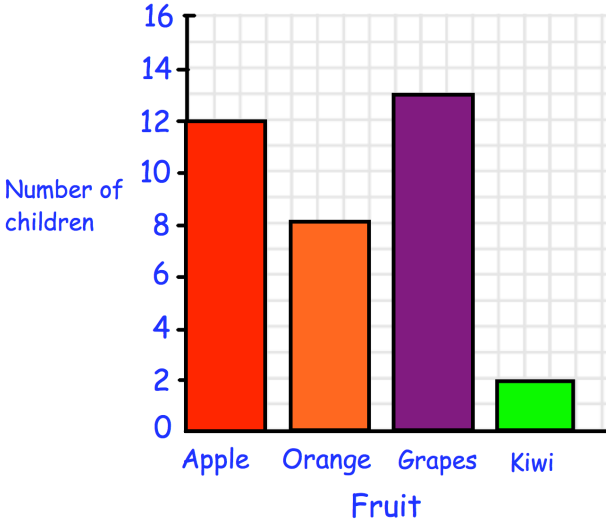

How many children like oranges?

How many children like grapes?

© Corbettmaths 2017